Les amis de 10

Lechemindesmaths.com

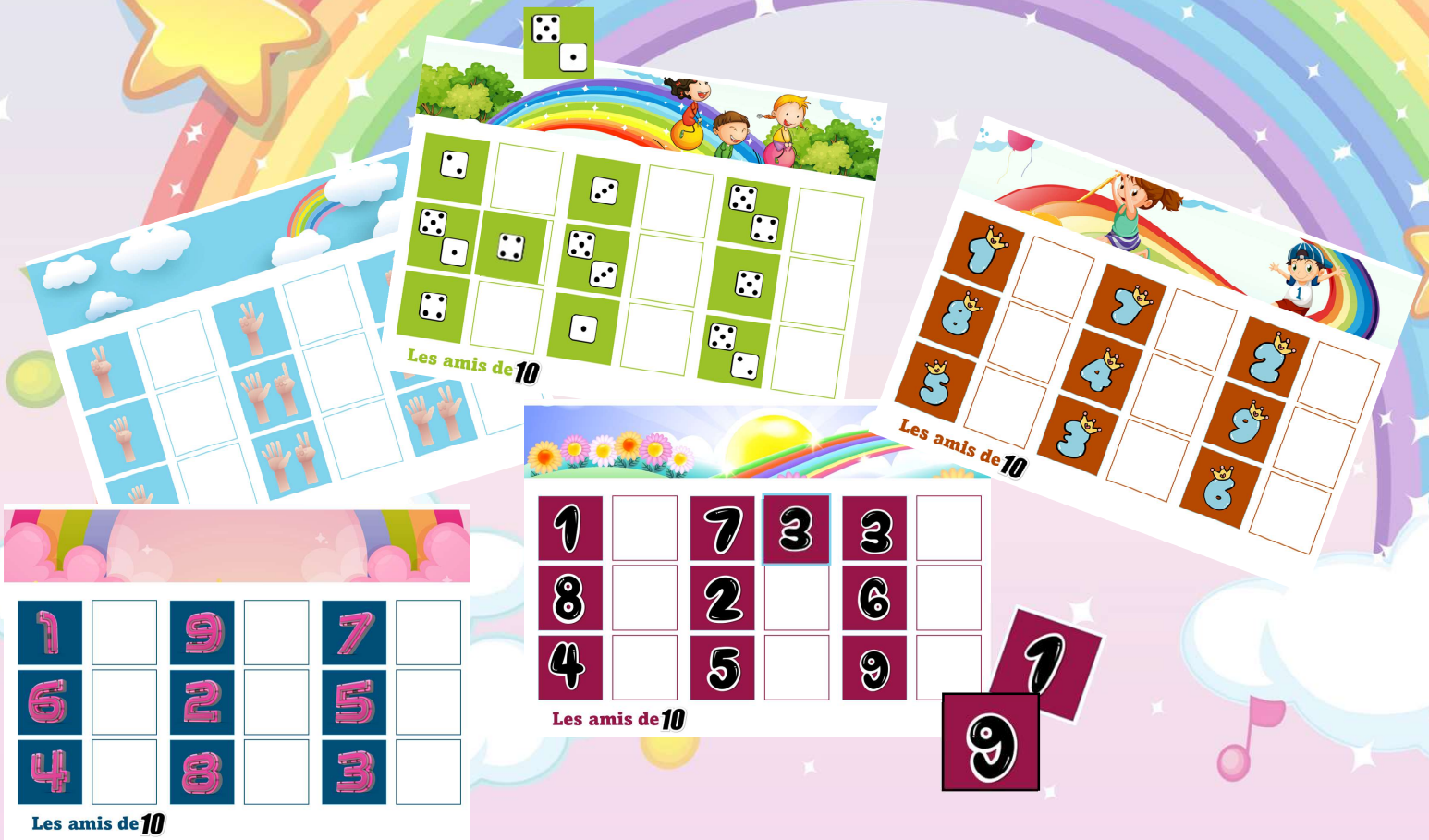

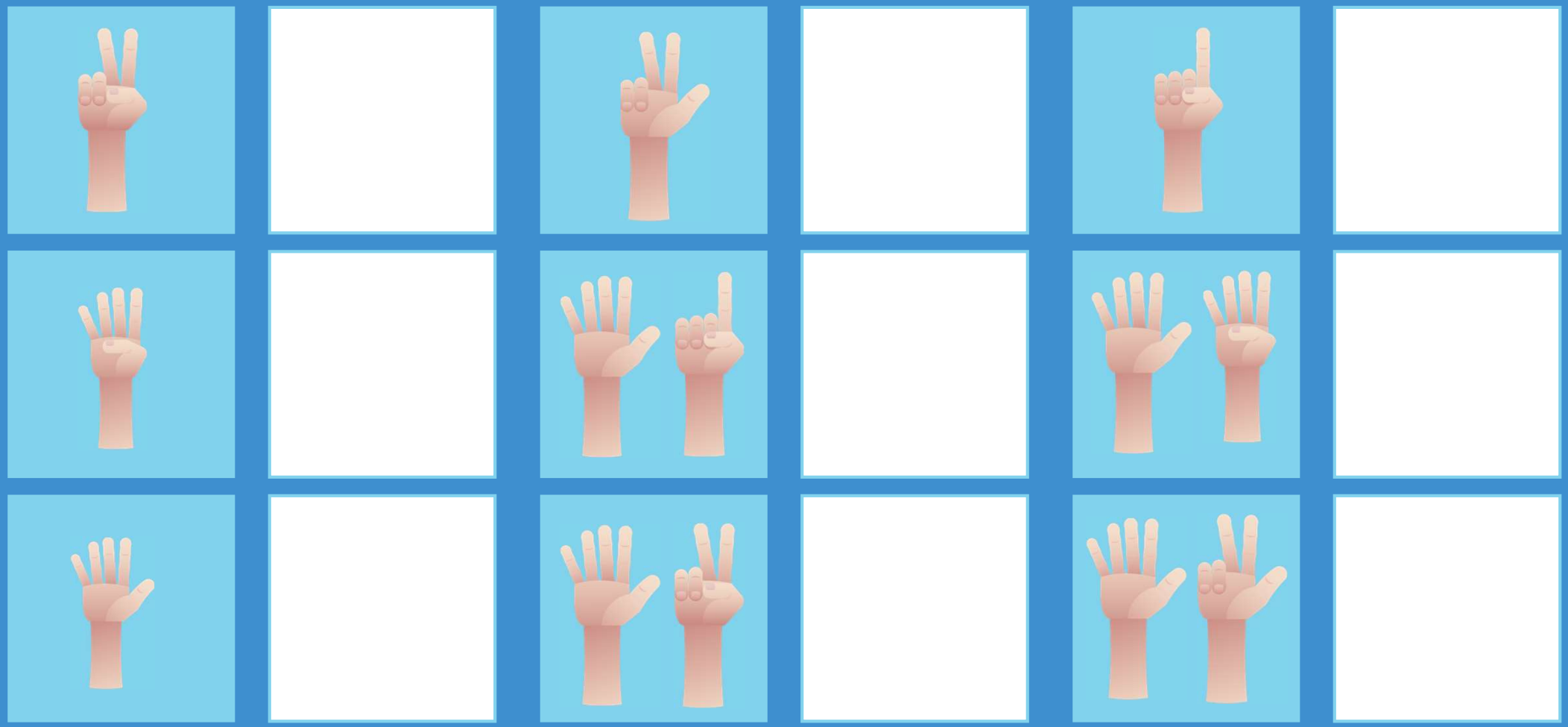

Les amis de 10

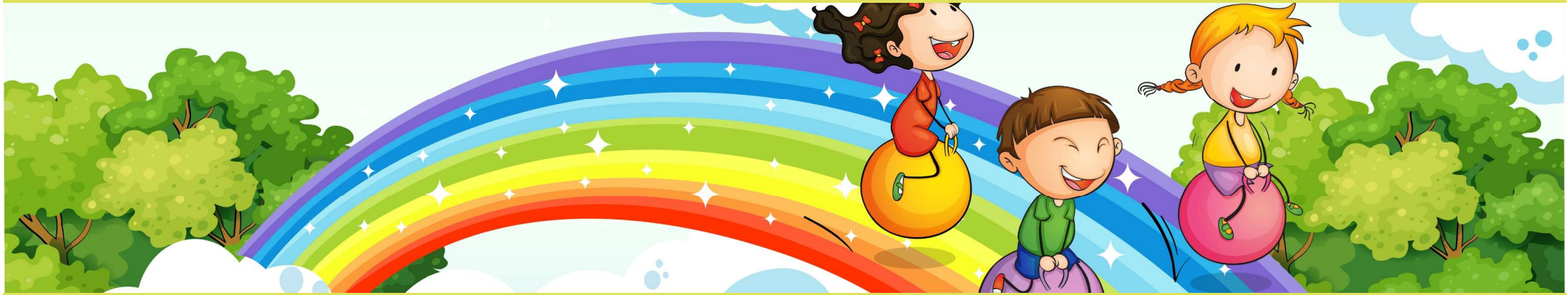

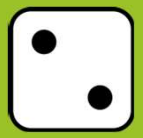		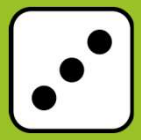		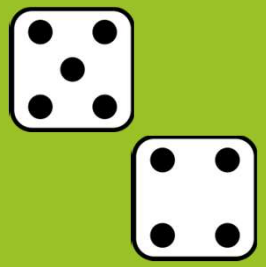	
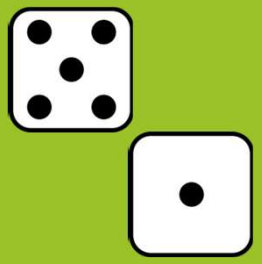		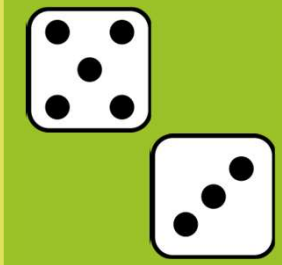		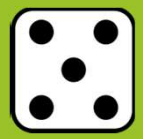	
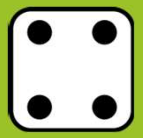		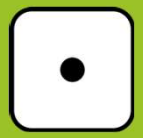		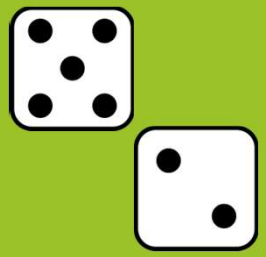	

Les amis de 10

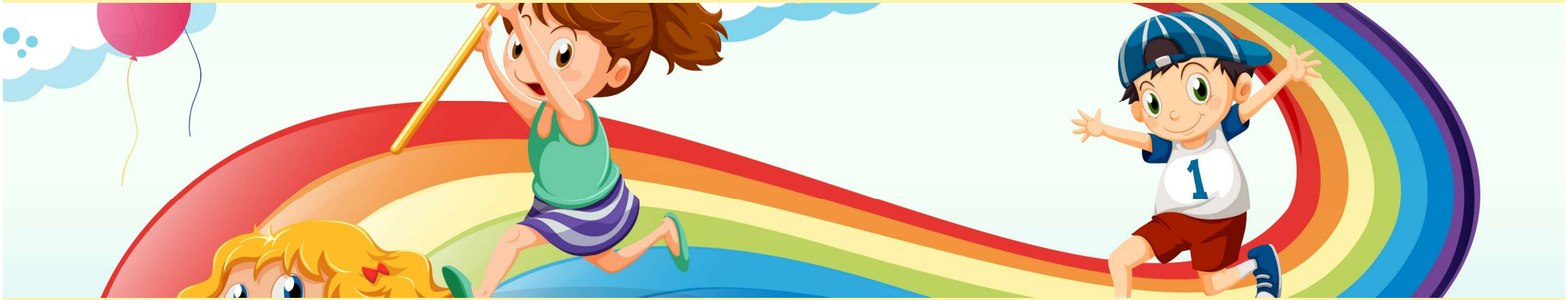

1		7		2	
8		4		9	
5		3		6	

Les amis de 10

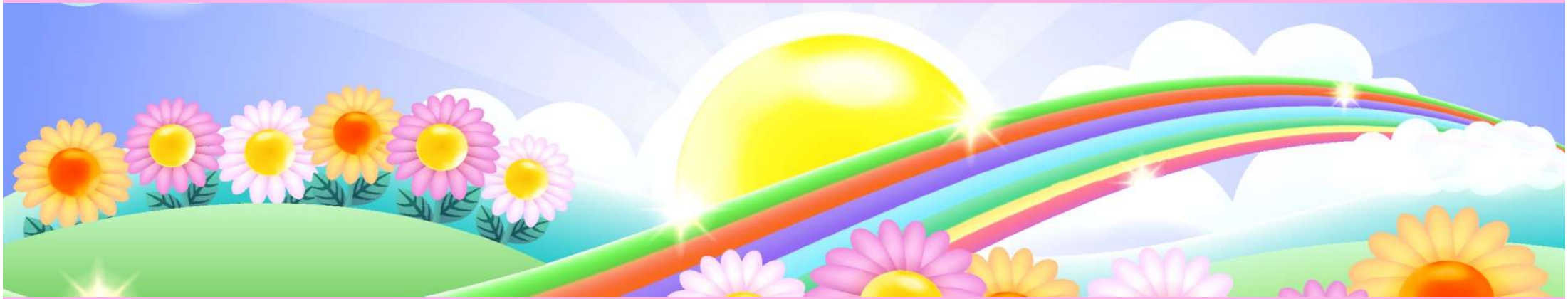

1		7		3	
8		2		6	
4		5		9	

Les amis de 10

1		9		7	
6		2		5	
4		8		3	

Les amis de 10

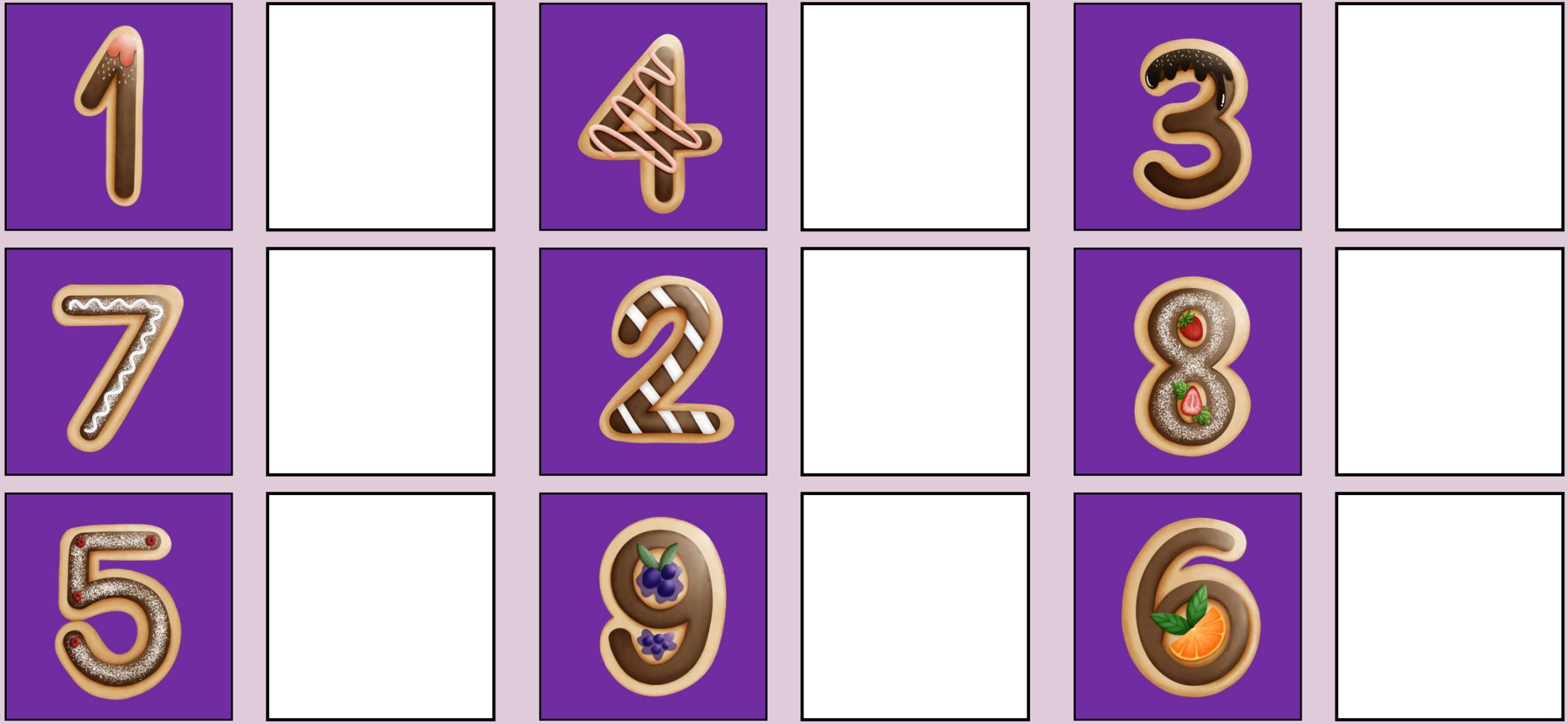

Les amis de 10

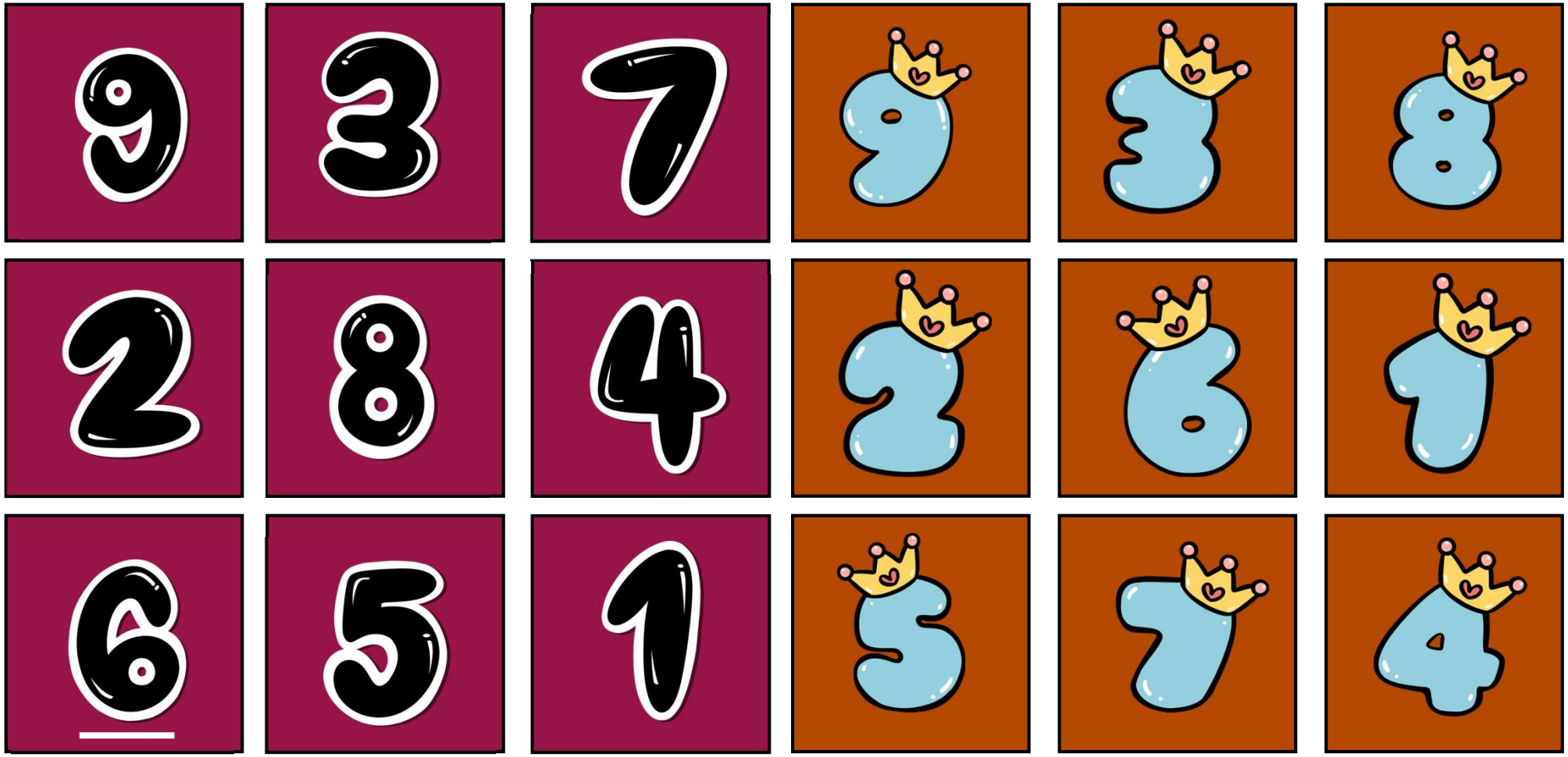

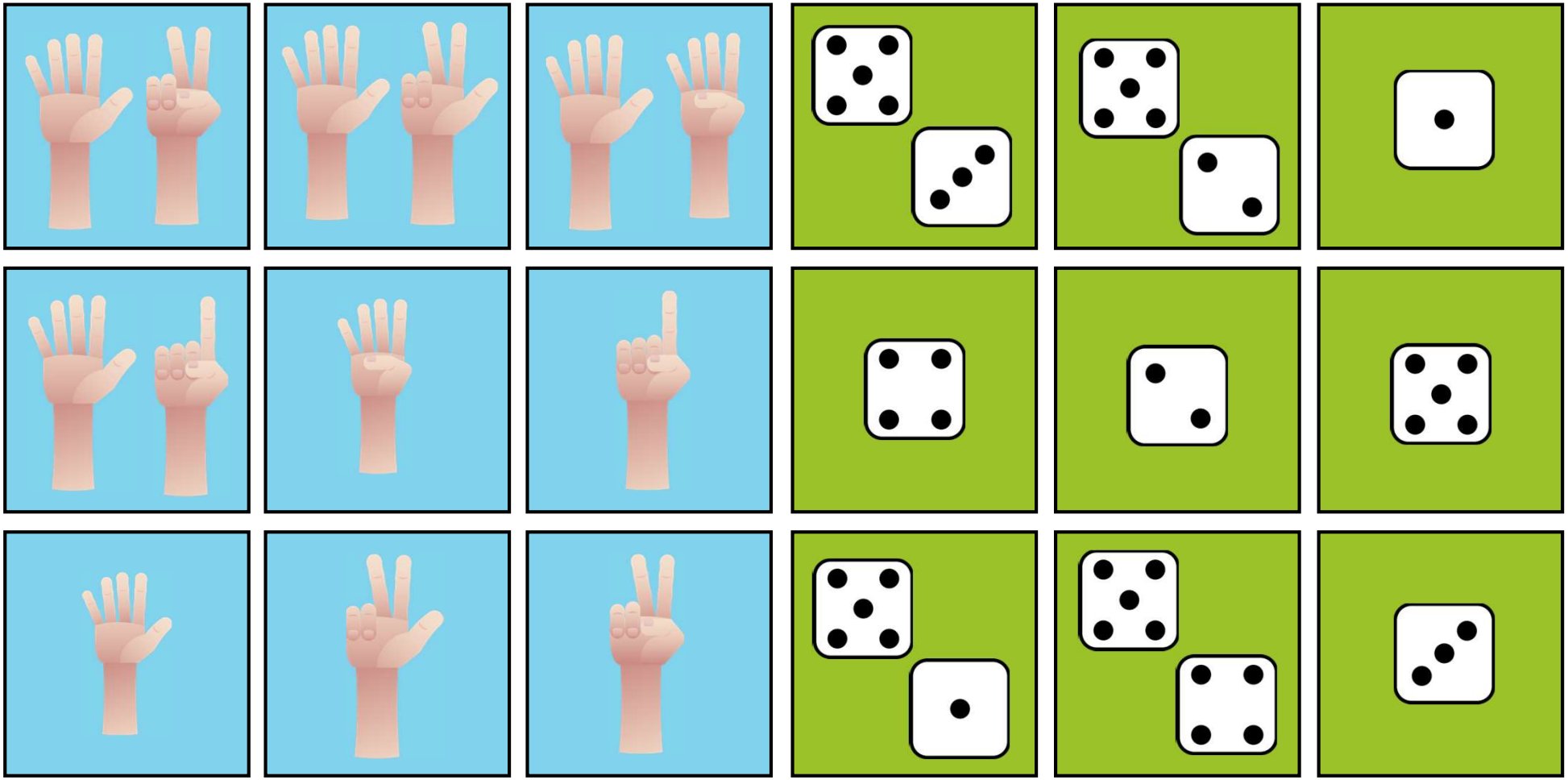

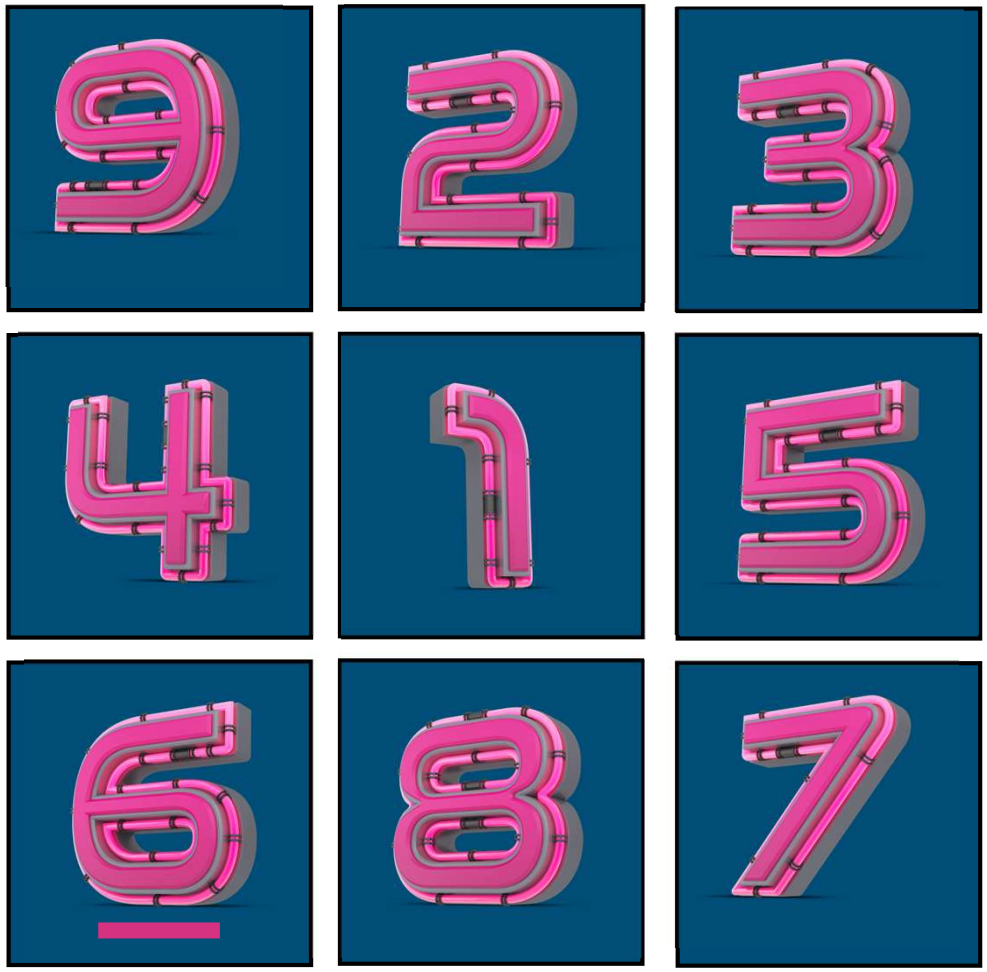

9 3 7 9 3 8
2 8 4 2 6 1
6 5 1 5 7 4

9
2
3
4
1
5
6
8
7

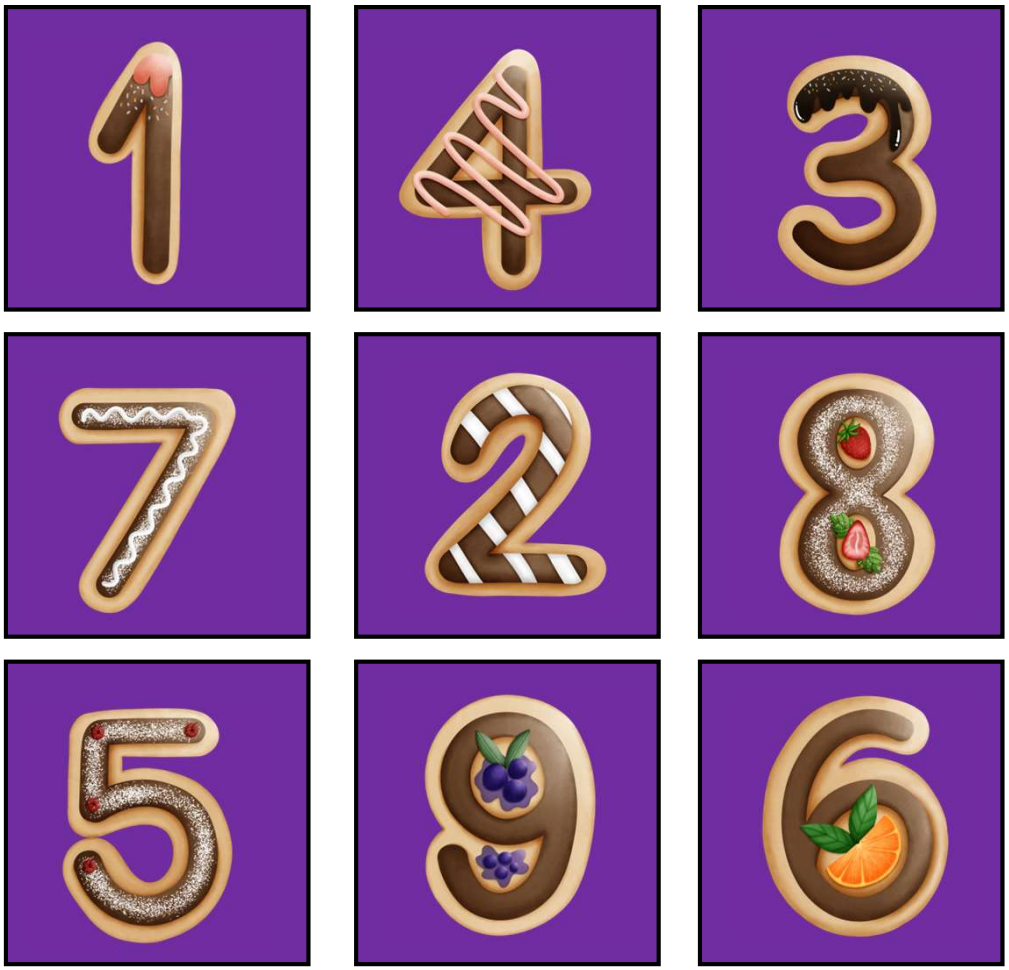
1
4
3
7
2
8
5
9
6